Chem 2062 Spring 2006
Quiz 2

1. For each of the compmounds below, first draw them 3-dimensionally, showing all hydrogens, p orbitals, π bonds, and lone pairs. Classify the following molecules as *aromatic*, *antiaromatic*, or *nonaromatic*, and briefly explain your choices:

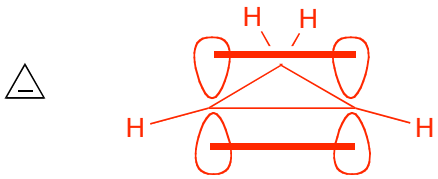

nonaromatic because there is an sp^3 carbon in the ring

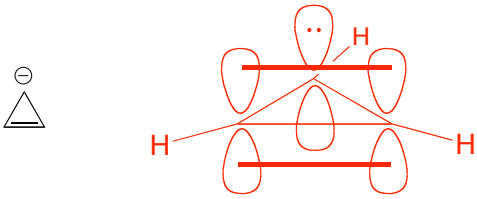

antiaromatic because there are 4 π electrons in adjacent parallel p orbitals
4 = 4N where N = 1

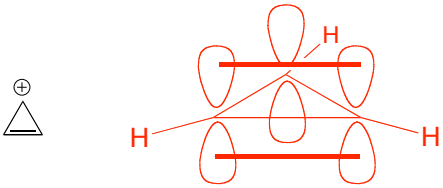

aromatic because there are 2 π electrons in adjacent parallel p orbitals
2 = 4N + 2 where N = 0

2. Name the following molecules:

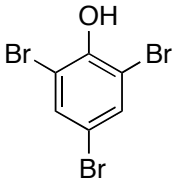

Name: 2.4.6-tribromophenol

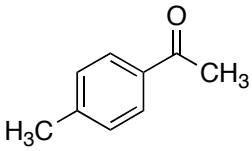

Name: *p*-methylacetophenone

3. Draw structures for the following names:

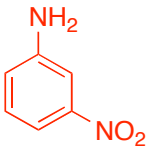

m-nitroaniline

3-

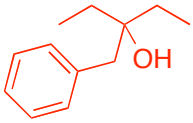

benzylpentan-3-ol